Pearson

Translating graphs

A LEVEL LINKS
Scheme of work: 1f. Transformations – transforming graphs – f(x) notation

Key points

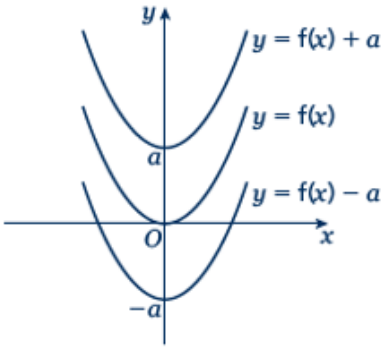

- The transformation $y = f(x) \pm a$ is a translation of $y = f(x)$ parallel to the y-axis; it is a vertical translation.

  As shown on the graph,
  - $y = f(x) + a$ translates $y = f(x)$ up
  - $y = f(x) - a$ translates $y = f(x)$ down.

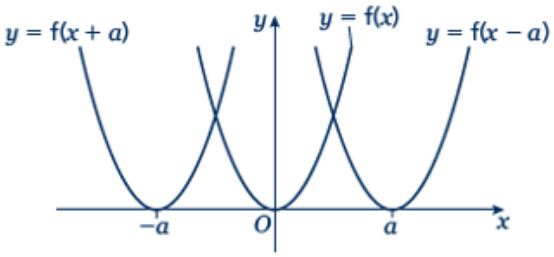

- The transformation $y = f(x \pm a)$ is a translation of $y = f(x)$ parallel to the x-axis; it is a horizontal translation.

  As shown on the graph,
  - $y = f(x + a)$ translates $y = f(x)$ to the left
  - $y = f(x - a)$ translates $y = f(x)$ to the right.

Examples

Example 1

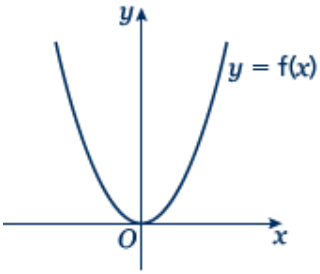

The graph shows the function $y = f(x)$.

Sketch the graph of $y = f(x) + 2$.

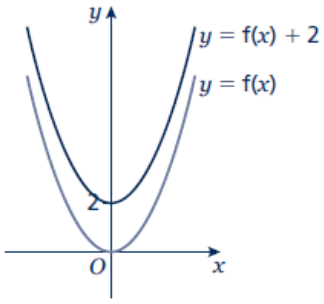	For the function $y = f(x) + 2$ translate the function $y = f(x)$ 2 units up.

Example 2

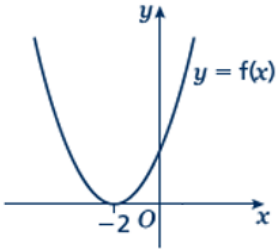

The graph shows the function $y = f(x)$.

Sketch the graph of $y = f(x - 3)$.

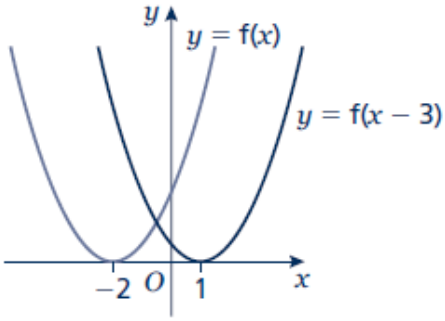	For the function $y = f(x - 3)$ translate the function $y = f(x)$ 3 units right.

Practice

1

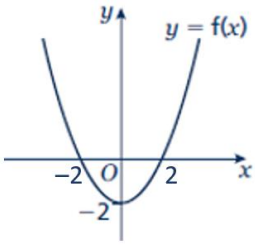

The graph shows the function $y = f(x)$.
Copy the graph and on the same axes sketch and label the graphs of $y = f(x) + 4$ and $y = f(x + 2)$.

2

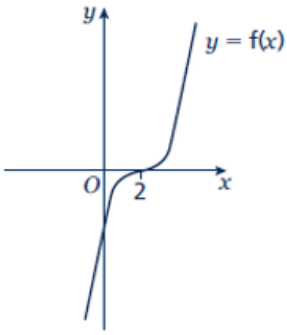

The graph shows the function $y = f(x)$.
Copy the graph and on the same axes sketch and label the graphs of $y = f(x + 3)$ and $y = f(x) - 3$.

3

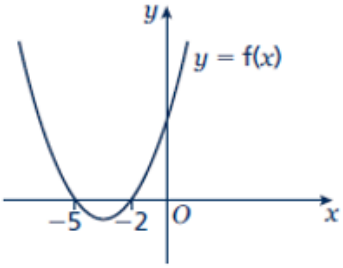

The graph shows the function $y = f(x)$.
Copy the graph and on the same axes sketch the graph of $y = f(x - 5)$.

4

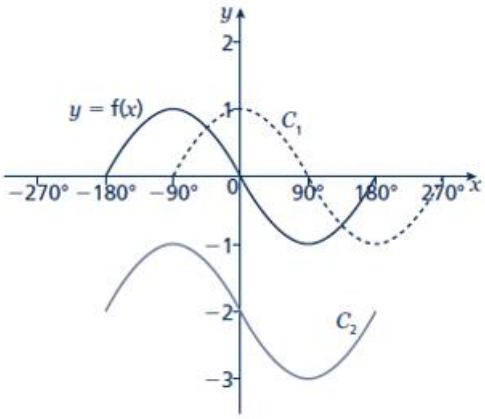

The graph shows the function $y = f(x)$ and two transformations of $y = f(x)$, labelled C_1 and C_2. Write down the equations of the translated curves C_1 and C_2 in function form.

5

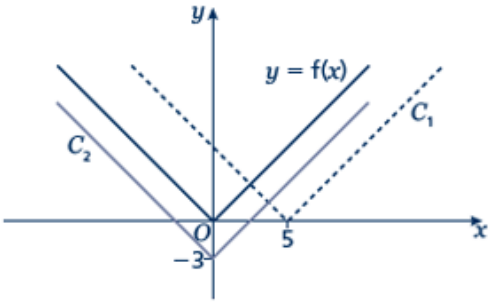

The graph shows the function $y = f(x)$ and two transformations of $y = f(x)$, labelled C_1 and C_2. Write down the equations of the translated curves C_1 and C_2 in function form.

6

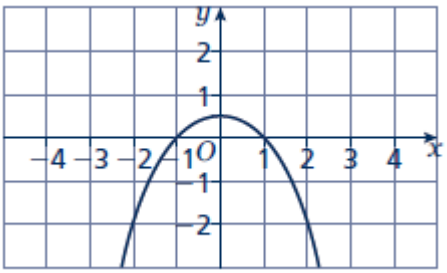

The graph shows the function $y = f(x)$.

a Sketch the graph of $y = f(x) + 2$

b Sketch the graph of $y = f(x + 2)$

Pearson

Stretching graphs

A LEVEL LINKS
Scheme of work: 1f. Transformations – transforming graphs – f(x) notation
Textbook: Pure Year 1, 4.6 Stretching graphs

Key points

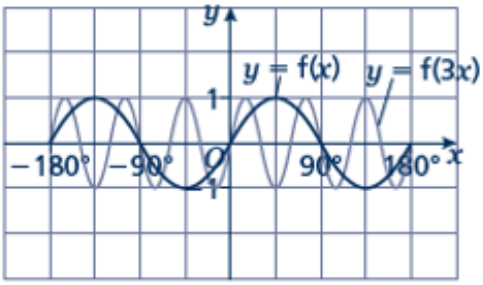

- The transformation $y = \mathrm{f}(ax)$ is a horizontal stretch of $y = \mathrm{f}(x)$ with scale factor $\frac{1}{a}$ parallel to the x-axis.

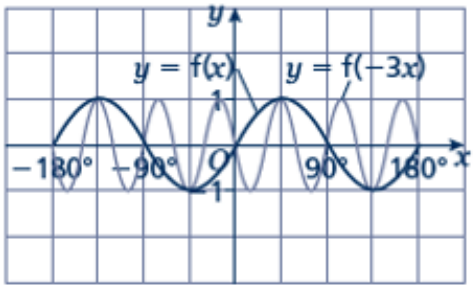

- The transformation $y = \mathrm{f}(-ax)$ is a horizontal stretch of $y = \mathrm{f}(x)$ with scale factor $\frac{1}{a}$ parallel to the x-axis and then a reflection in the y-axis.

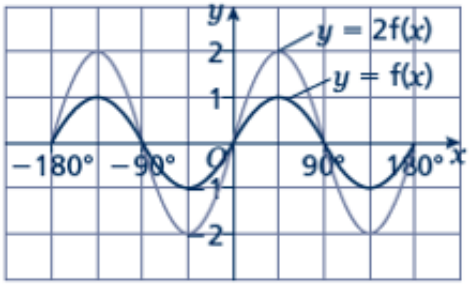

- The transformation $y = a\mathrm{f}(x)$ is a vertical stretch of $y = \mathrm{f}(x)$ with scale factor a parallel to the y-axis.

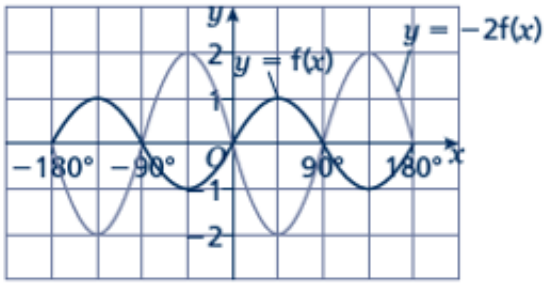

- The transformation $y = -a\mathrm{f}(x)$ is a vertical stretch of $y = \mathrm{f}(x)$ with scale factor a parallel to the y-axis and then a reflection in the x-axis.

Examples

Example 3

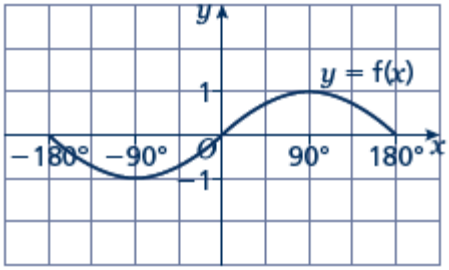

The graph shows the function $y = f(x)$.

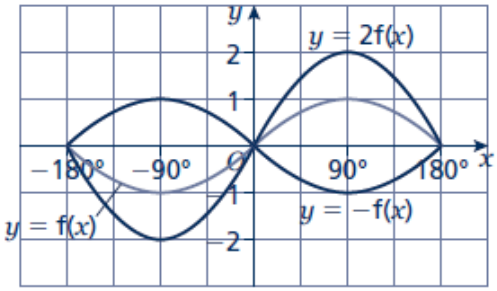

Sketch and label the graphs of $y = 2f(x)$ and $y = -f(x)$.

The function $y = 2f(x)$ is a vertical stretch of $y = f(x)$ with scale factor 2 parallel to the y-axis.

The function $y = -f(x)$ is a reflection of $y = f(x)$ in the x-axis.

Example 4

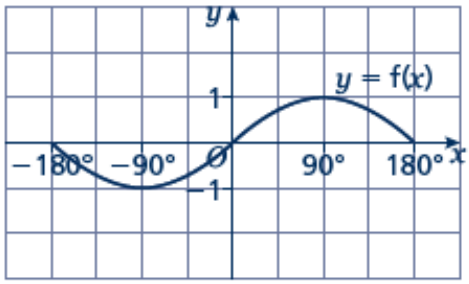

The graph shows the function $y = f(x)$.

Sketch and label the graphs of $y = f(2x)$ and $y = f(-x)$.

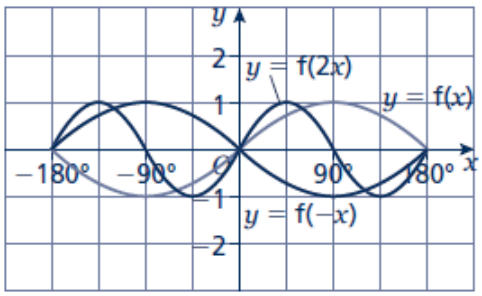

The function $y = f(2x)$ is a horizontal stretch of $y = f(x)$ with scale factor $\frac{1}{2}$ parallel to the x-axis.

The function $y = f(-x)$ is a reflection of $y = f(x)$ in the y-axis.

Pearson

Practice

7

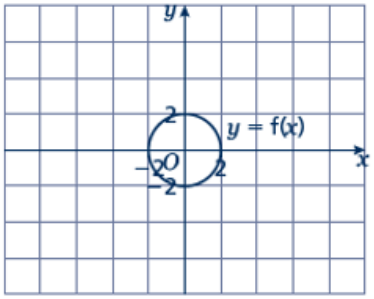

The graph shows the function $y = f(x)$.

a Copy the graph and on the same axes sketch and label the graph of $y = 3f(x)$.

b Make another copy of the graph and on the same axes sketch and label the graph of $y = f(2x)$.

8

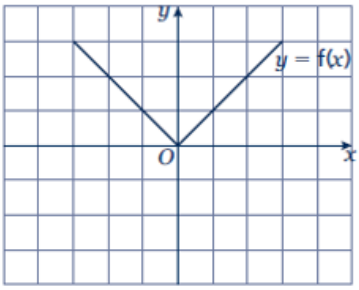

The graph shows the function $y = f(x)$. Copy the graph and on the same axes sketch and label the graphs of $y = -2f(x)$ and $y = f(3x)$.

9

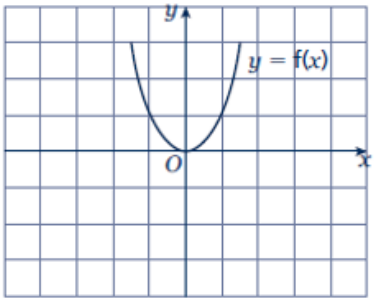

The graph shows the function $y = f(x)$. Copy the graph and, on the same axes, sketch and label the graphs of $y = -f(x)$ and $y = f\left(\frac{1}{2}x\right)$.

10

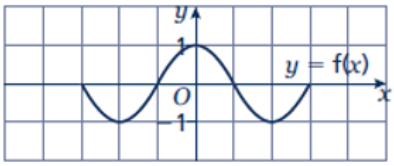

The graph shows the function $y = f(x)$. Copy the graph and, on the same axes, sketch the graph of $y = -f(2x)$.

11

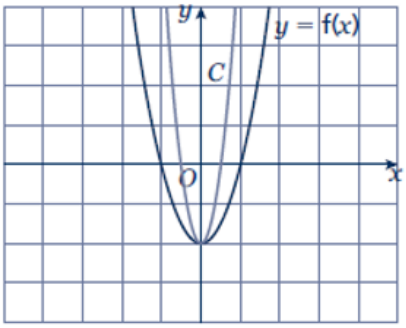

The graph shows the function $y = f(x)$ and a transformation, labelled C.
Write down the equation of the translated curve C in function form.

12

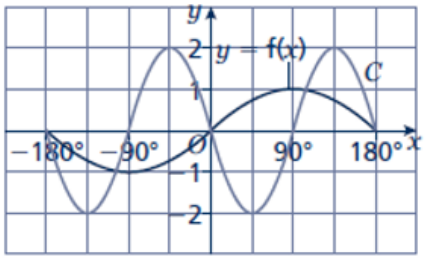

The graph shows the function $y = \mathrm{f}(x)$ and a transformation labelled C.
Write down the equation of the translated curve C in function form.

13

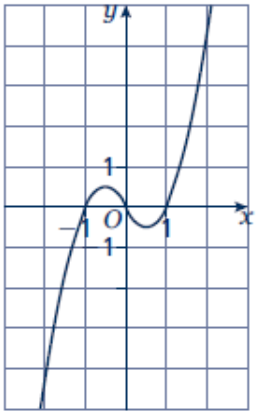

The graph shows the function $y = \mathrm{f}(x)$.

a Sketch the graph of $y = -\mathrm{f}(x)$.

b Sketch the graph of $y = 2\mathrm{f}(x)$.

Extend

14 **a** Sketch and label the graph of $y = \mathrm{f}(x)$, where $\mathrm{f}(x) = (x - 1)(x + 1)$.

b On the same axes, sketch and label the graphs of $y = \mathrm{f}(x) - 2$ and $y = \mathrm{f}(x + 2)$.

15 **a** Sketch and label the graph of $y = \mathrm{f}(x)$, where $\mathrm{f}(x) = -(x + 1)(x - 2)$.

b On the same axes, sketch and label the graph of $y = \mathrm{f}\left(-\frac{1}{2}x\right)$.

Answers

1

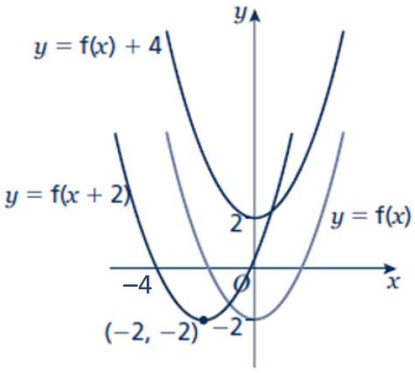

2

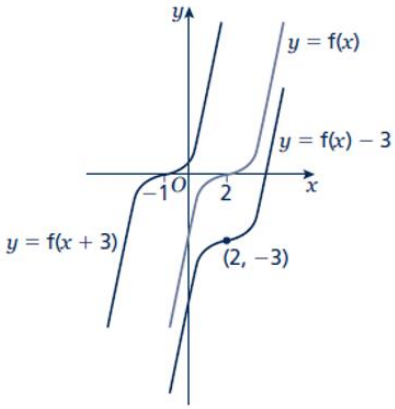

3

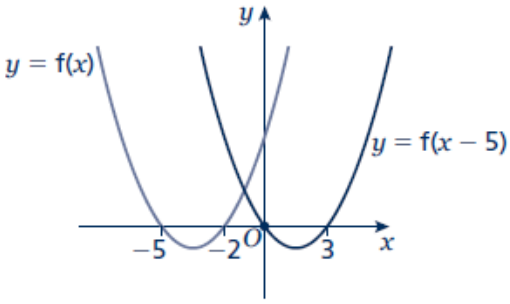

4 C_1: $y = \mathrm{f}(x - 90°)$
C_2: $y = \mathrm{f}(x) - 2$

5 C_1: $y = \mathrm{f}(x - 5)$
C_2: $y = \mathrm{f}(x) - 3$

6 **a**

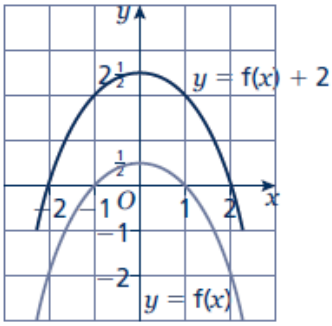

b

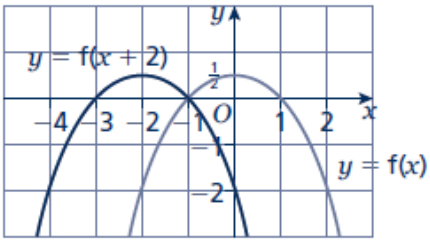

7 **a**

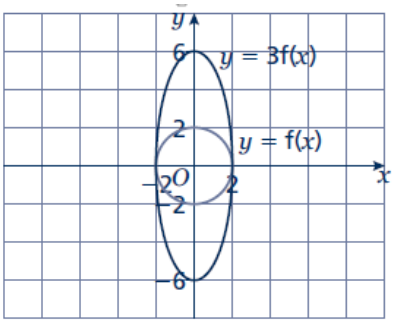

b

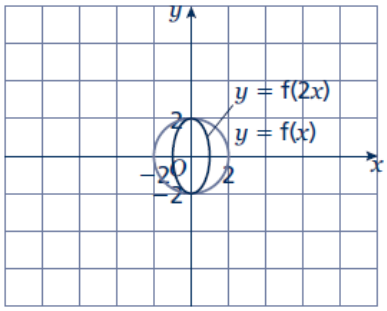

8

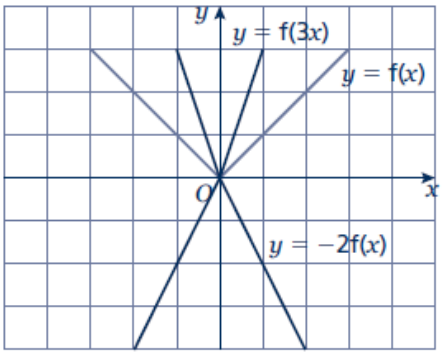

9

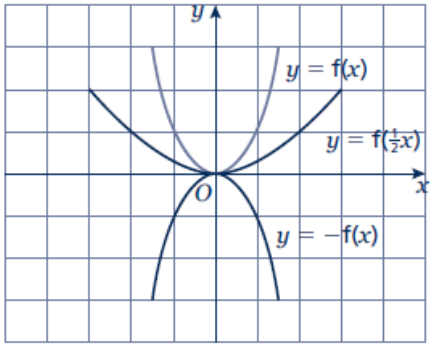

10

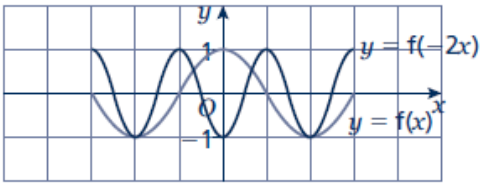

11 $y = \mathrm{f}(2x)$

12 $y = -2\mathrm{f}(2x)$ or $y = 2\mathrm{f}(-2x)$

13 **a**

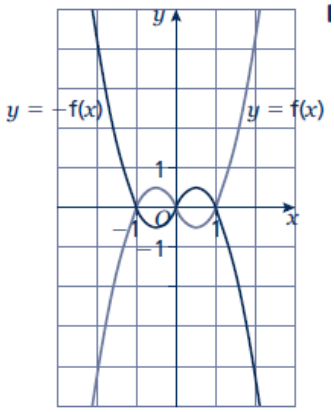

b

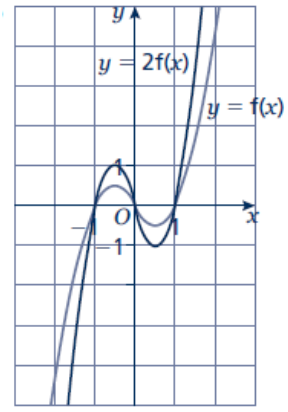

14

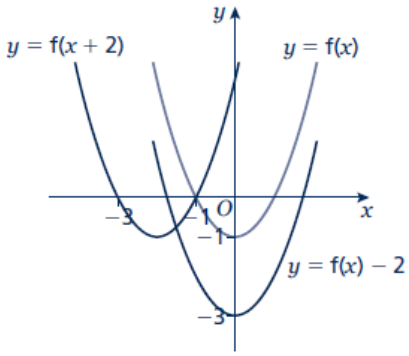

15

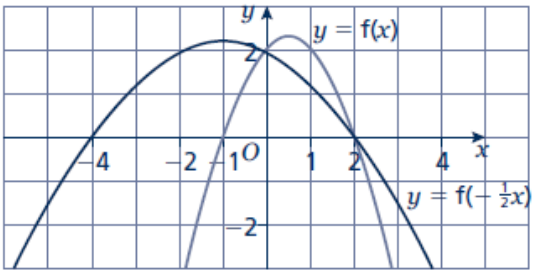